DINOS LOVE NUMBERS

COUNT THE CREATURES

Test your counting skills with the questions below.

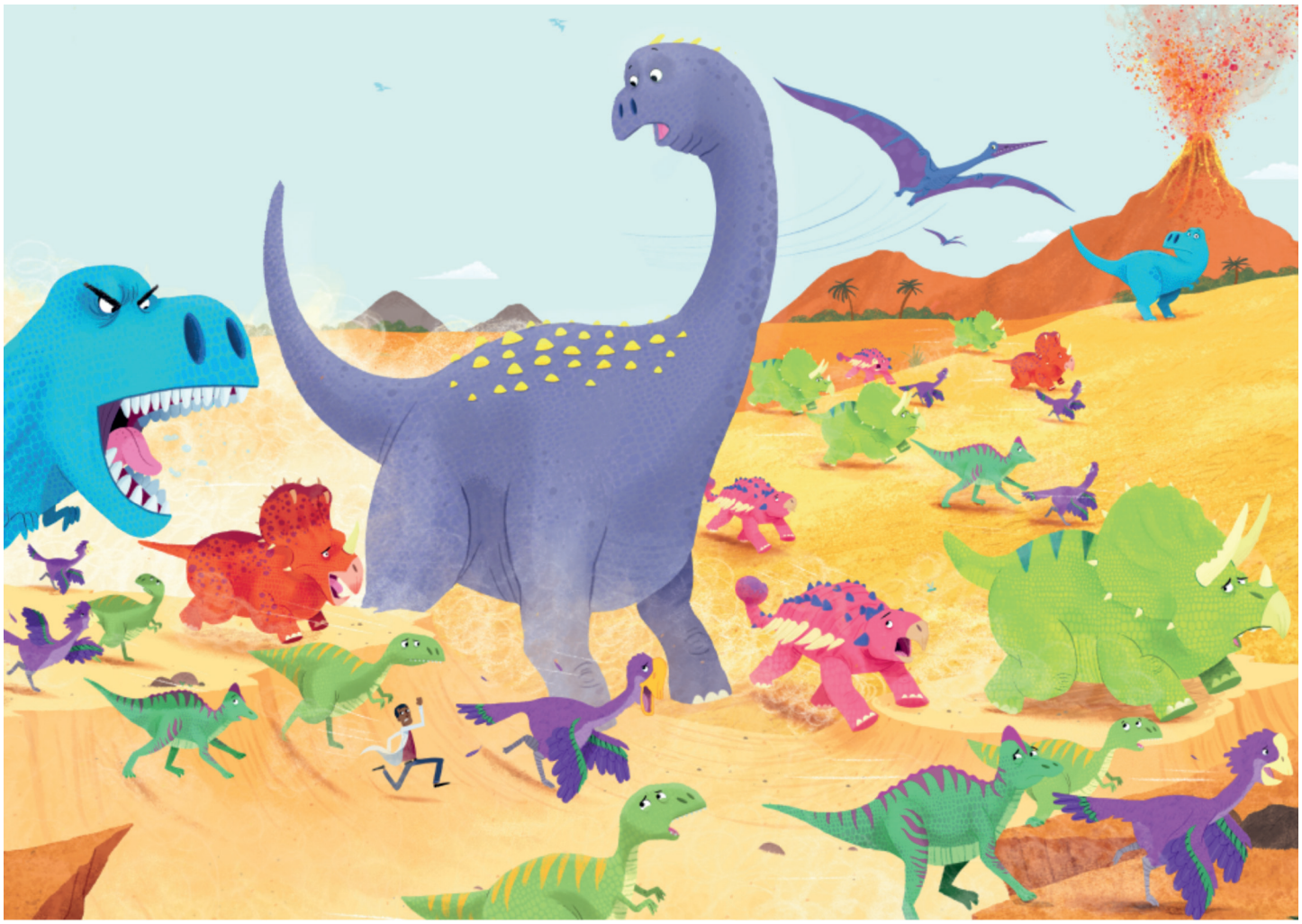

1. How many blue dinosaurs can you count in the scene above? .....

2. How many dinosaurs with feathers can you count in the scene above? .....

3. How many red dinosaurs can you count in the scene above? .....

4. How many dinosaurs with wings can you count in the scene above? .....

5. How many people can you count in the scene above? .....

Answers: Q1. 2 Q2. 7 Q3. 2 Q4. 9 Q5. 1

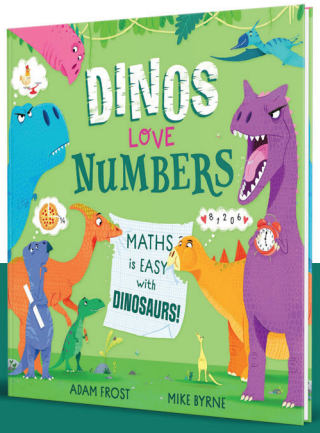

Illustrations © Mike Byrne, 2023

Check out *Dinos Love Numbers* for more dinosaur fun

Discover more at HachetteSchools.co.uk

DINOS LOVE NUMBERS

DINOS SMALL AND TALL

Some dinosaurs were very small, and some were very large. Using the boxes, put the dinosaurs in height order from 1 to 6, with 1 being the smallest and 6 the tallest.

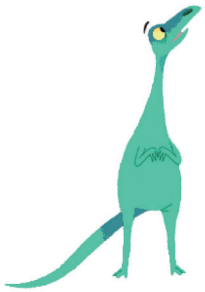

COMPSOGNATHUS
0.3 metres

☐

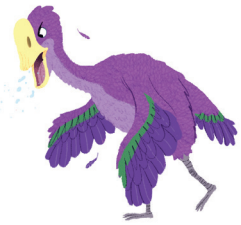

ANZU
2 metres

☐

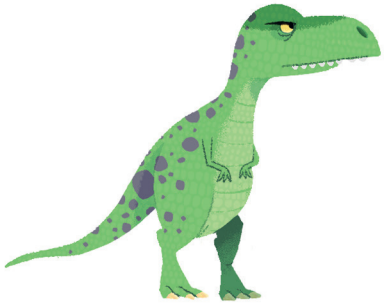

VELOCIRAPTOR
0.7 metres

☐

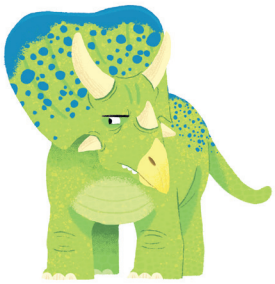

TOROSAURUS
2.2 metres

☐

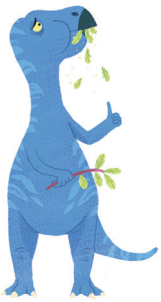

IGUANADON
2.5 metres

☐

ALLOSAURUS
4.5 metres

☐

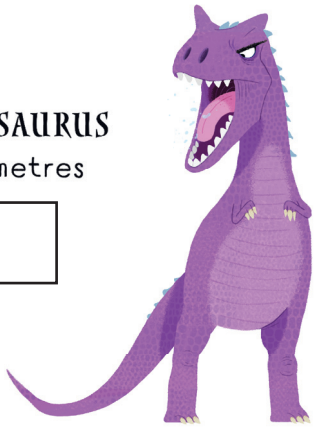

Answers from smallest to largest: Compsognathus, Velociraptor, Anzu, Torosaurus, Iguanodon, Allosaurus.

Illustrations © Mike Byrne, 2023

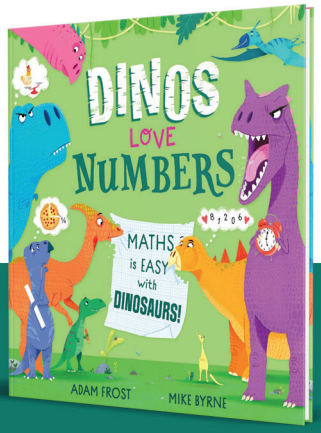

Check out *Dinos Love Numbers* for more dinosaur fun

Discover more at HachetteSchools.co.uk

DINOS LOVE NUMBERS

STEGOSAURUS SUMS

Can you work out these dinosaur sums?

If 3 Stegosauruses were standing next to 4 T. Rexes, how many dinosaurs would there be in total?

.....

If a Brachiosaurus eats 5 apples a day, how many would it have eaten after 5 days?

.....

There are 15 Hadrosaurus in 3 equal herds. How many are in each herd?

.....

Anzus were 2 metres tall. If you were half as tall as an Anzu, how tall would you be?

.....

If a dinosaur does 2 poos a day, how many poos will it do a week?

.....

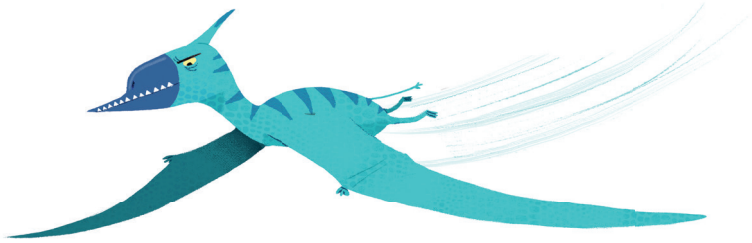

Answers: Q1. 7 Q2. 25 Q3. 5 Q4. 1 metre Q5. 14

Check out *Dinos Love Numbers* for more dinosaur fun

Discover more at HachetteSchools.co.uk

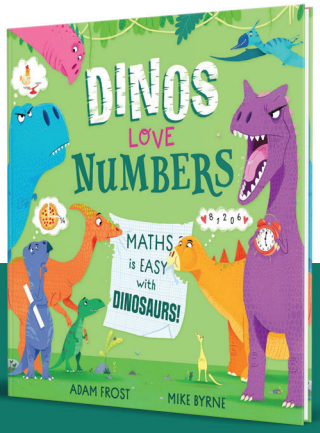

Illustrations © Mike Byrne, 2023

DINOS LOVE NUMBERS

DESIGN YOUR OWN DINO

Now draw your very own dinosaur using your brightest colouring pencils. When you've finished, give your dinosaur a fun name and complete the sentences describing them below.

My dinosaur is called .....

My dinosaur is ..... metres tall.

My dinosaur eats .....

My dinosaur's special skill is .....

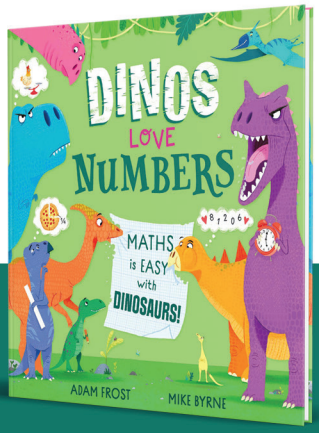

Illustrations © Mike Byrne, 2023

Check out *Dinos Love Numbers* for more dinosaur fun

Discover more at HachetteSchools.co.uk